SURAJ SCHOOL

Delhi Road, Rewari - 123106

A Global Senior Secondary CBSE English Medium School

www.surajschoolrewari.com rewari@surajschool.com 9992306133, 01274-240066

Summer Holiday Homework
(2024-25)
CLASS –II

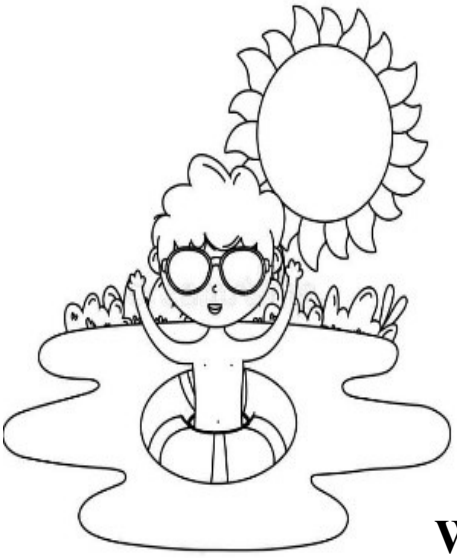

"Summers are back

Holidays are here

Days of Fun

Have just begun

We can stroll here & there

We can roll here & there

We can sleep when we want

It's the time to beat the heat

With a Yummy Ice-cream treat."

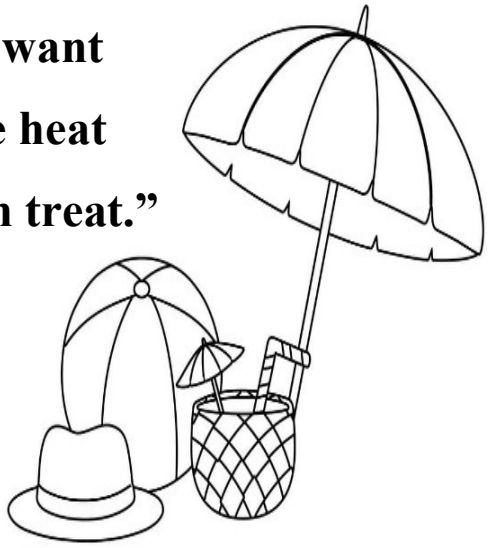

ENJOY YOUR SUMMER VACATIONS!!

SURAJ SCHOOL

Delhi Road, Rewari - 123106

A Global Senior Secondary CBSE English Medium School

www.surajschoolrewari.com rewari@surajschool.com 9992306133, 01274-240066

HOLIDAY HOMEWORK (2024-25)
CLASS- II

"Genius is one percent inspiration and ninety-nine percent perspiration. As a result, a genius is often a talented person who has simply done all of his/her work on time".

Dear Parent

Summer vacations are full of fun and frolic. We get up early in the morning, play with our friends, go out for picnics and explore new places. There is a lot more to do to make the vacations more interesting, exciting, meaningful and full of fun.

To keep our little ones indoors in the sweltering heat and to utilise their time with constructive and creative activities, we are sending a few activities that would help the child to get a grasp of the work done in the school. Wishing you and your ward an exciting, enriching and exhilarating vacation.

Here are some activities given to help you child become independent and confident:-

INDEPENDENT ME

Make your child independent by making him/ her do various day-to-day activities like:-

- Buttoning and unbuttoning the shirt.
- Learn to wear shoes and socks.
- Taking bath independently.
- Folding their clothes.
- Arranging toys properly in the cupboard.
- Learn how to zip their school bag and clothes.

IMBIBING SOCIAL SKILLS

'Alone we can do so little; together we can do so much.'

Encourage your child to:-

- Greet with a smile when someone comes to the house.
- Go outdoors and play with his/her friends.
- Share the toys and things with their friends and siblings.
- Use magical words THANK YOU, SORRY, EXCUSE ME and PLEASE.
- Sit at the dining table with the family to eat using proper table manners.

Note: Kindly go through the instructions carefully and do the needful accordingly.

a) Classes I-II entire Homework to be done in the given worksheets
b) Detailed homework to be done in the concerned subject notebook
c) Well labelled Holiday homework to be submitted to the concerned Class Teacher/Subject Teacher on **Wednesday July 05, 2024.**

Wishing you all a very Happy Summer Break!!

ENGLISH

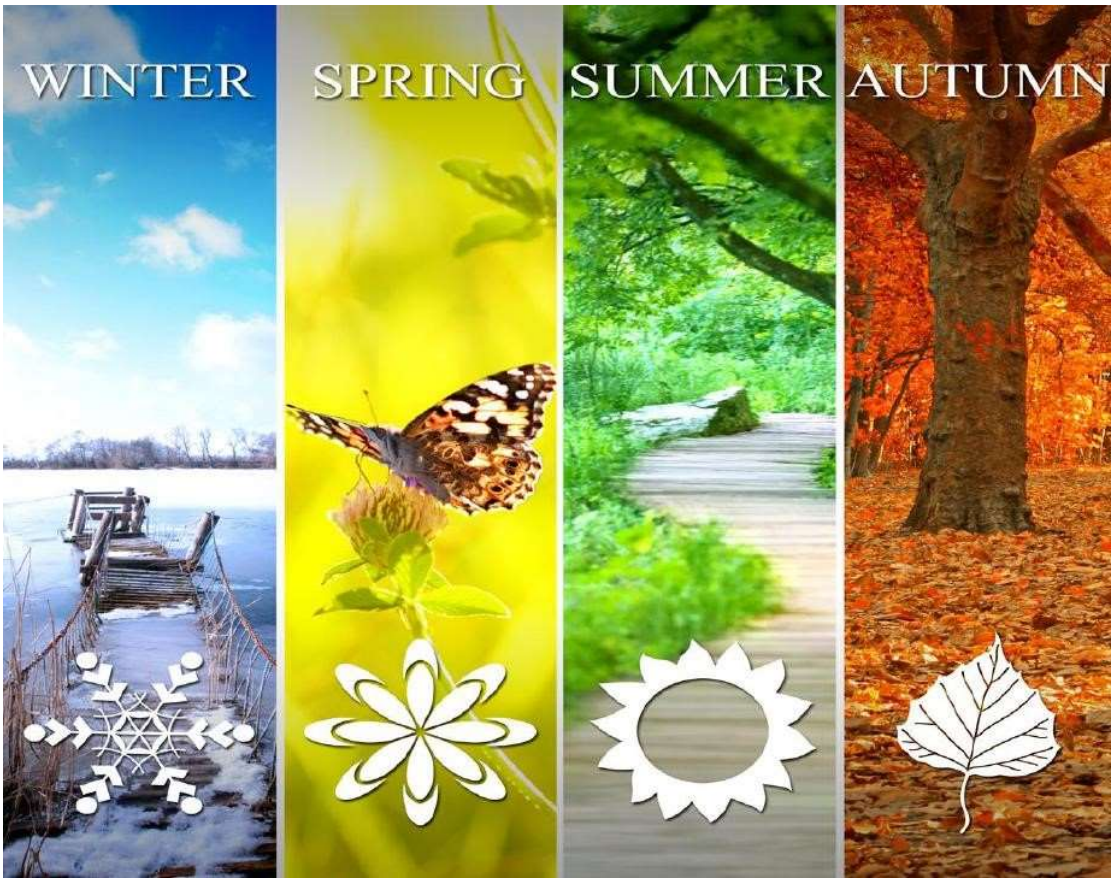

Write five sentences about your favourite season.

1._____.

2._____.

3._____.

4._____.

5._____.

Write the plural form of the given nouns: -

Singular	**Plural**
Book	_____
Shop	_____
Bush	_____
Dish	_____
Cherry	_____
Fox	_____

Box _____

Peach _____

Shelf _____

fruit word search

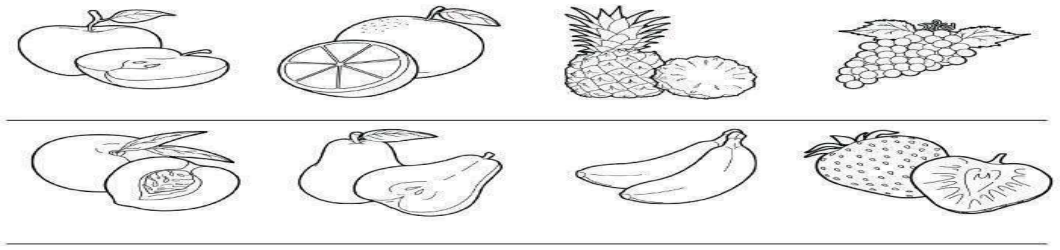

1. Write the name of the fruit in the space provided.
2. Find the word in the word search puzzle.
(Words only run across and down.)

s	t	r	a	w	b	e	r	r	y
o	r	a	n	j	e	p	e	a	r
r	m	e	h	o	a	e	w	n	a
a	b	a	b	a	n	a	n	a	p
n	x	p	a	i	r	c	e	y	p
g	r	a	p	e	s	h	k	a	l
e	p	i	n	e	a	p	p	l	e

HINDI

प्रश्न १

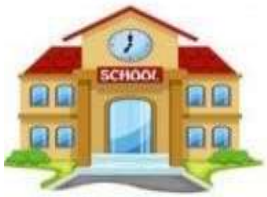

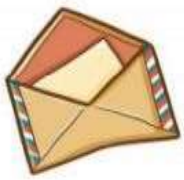

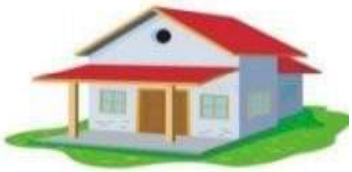

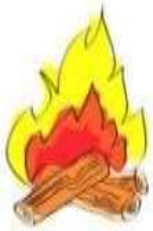

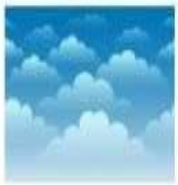

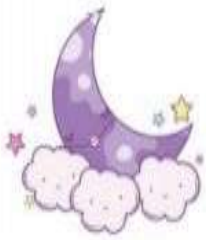

- चित्र देख कर तीन - तीन पर्यायवाची शब्द लिखो-

---------- ---------- ----------

---------- ---------- ---------- ----------

--------- ---------- ----------

---------- ---------- ----------

- -----

---------- ---------- ----------

- -----

---------- ---------- ----------

- -----

प्रश्न २

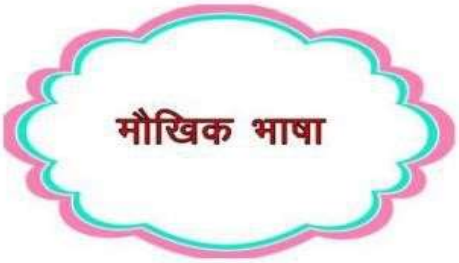

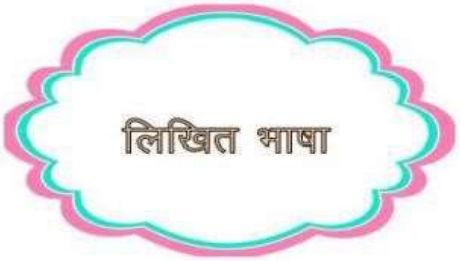

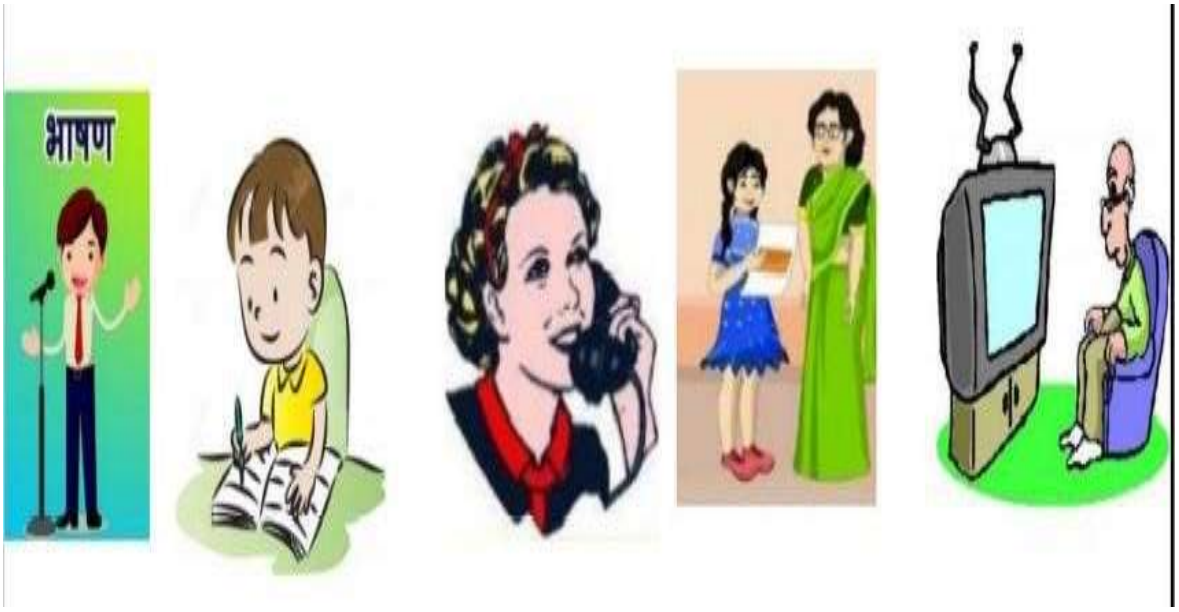

मिलान करो- भाषा के रूप

प्रश्न ३ शब्दों को चित्रों से जोड़ कर वाक्य बनाओ।

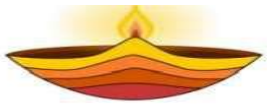

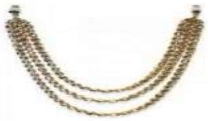

घी के .....

गले का .....

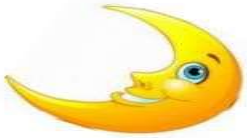

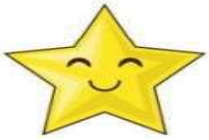

ईद का .....

आँखों का .....

प्रश्न 4 अपनी कापी में स्वर 2 बार लिखो ।(सुन्दर लेख)

प्रश्न 5 हिंदी में वर्णों की संख्या ३३ होती है आप अपनी कापी में सभी वर्णों को सुन्दर लेख में लिखो व याद करो।

प्रश्न 6 गर्मियों की ऋतु में खाए जाने वाले ५ फलों और ५ सब्जियों के नाम लिखो तथा उनके चित्र भी लगाओ/ बनाओ।

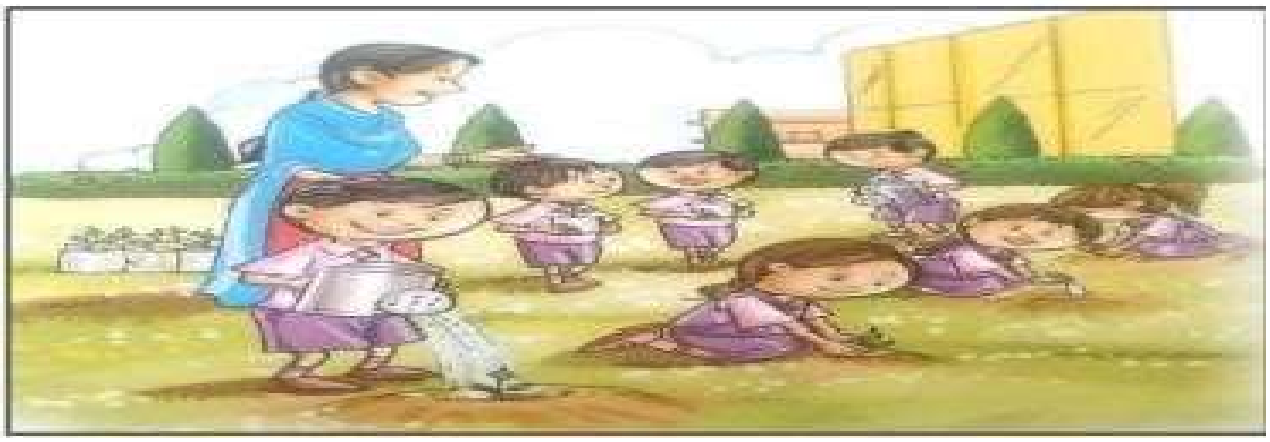

चित्र वर्णन करिए—

SURAJ EDUCATION

प्रश्न 7

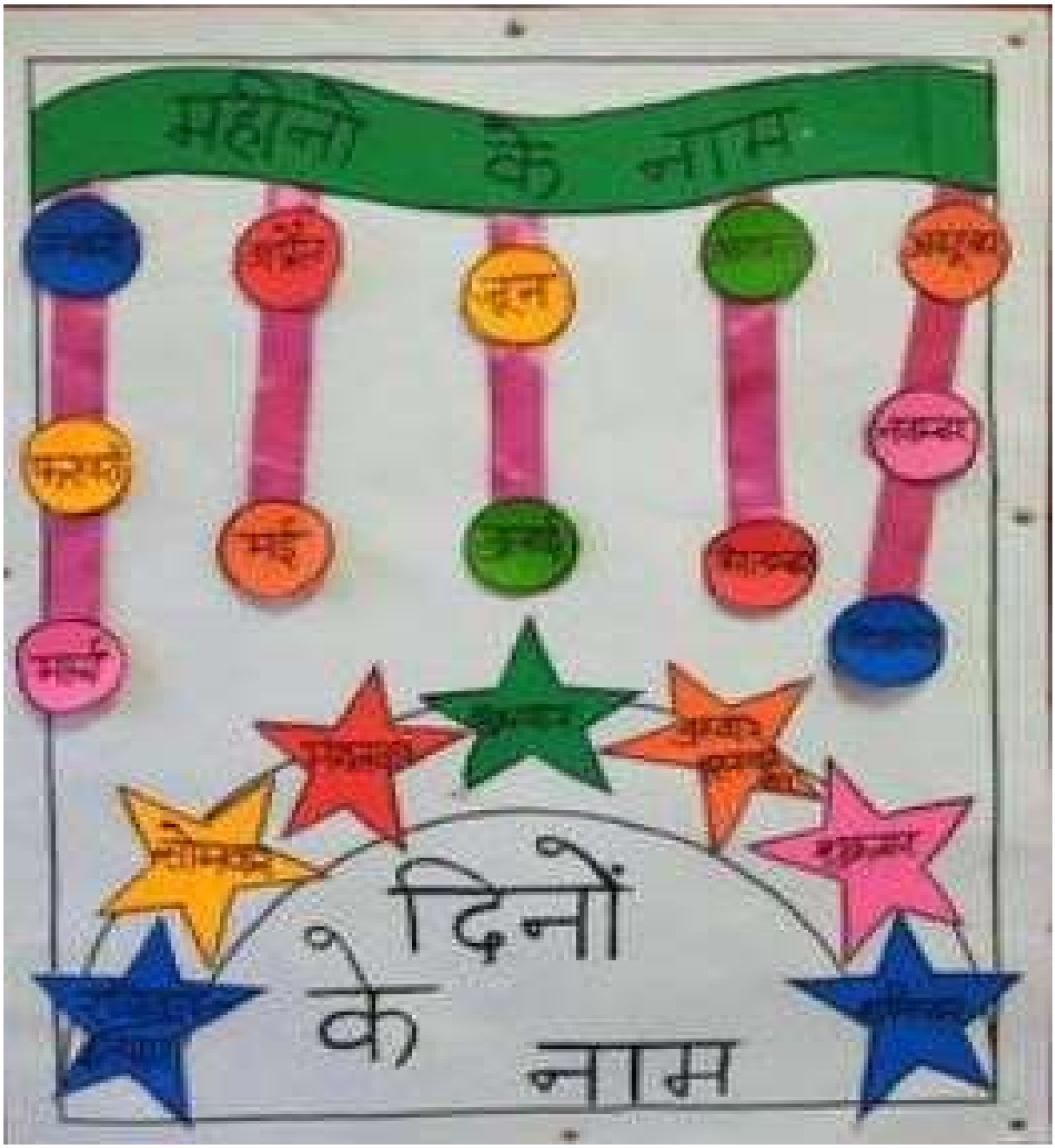

क्रियात्मक कार्य अपनी कॉपी में महीनों के नाम व दिनों के नाम सुंदर लेख में लिखो।

SUBJECT : MATHS

Q1. Complete the following questions from the given hints:-

162	328	273	184		
680			204	127	95
755			827	951	616

In the table, Can you find?

A number between 100 and 150	
A number between 900 and 1000	
A number smaller than 100	
A number between 300 and 400	
A number that has 6 tens	
A number that has 5 ones	
A number that has 6 hundreds.	
A number that has 2 digits the same.	
A number with no tens	

Q2.

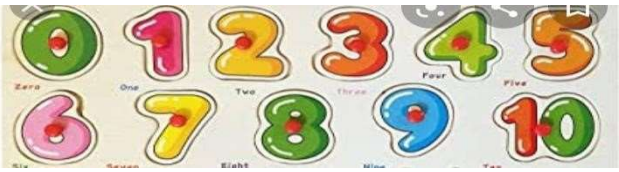

Write the smallest and greatest number in each set and Arrange them in Ascending order:-

	Smallest	Greatest	Ascending order
1,3,5,4			
3,0,7,2			

9, 8,5,1			
6,7,4,0			
5,9,2,1			
3,6,10,8			

Q3. Fill in the blanks with <,> or =.

a) 116 ____ 142

b) 233 ____ 147

c) 203 ____ 349

d) 382 ____ 209

e) 232 ____. 109

f) 159 ___ 240

g) 304 ____ 110

Q4.

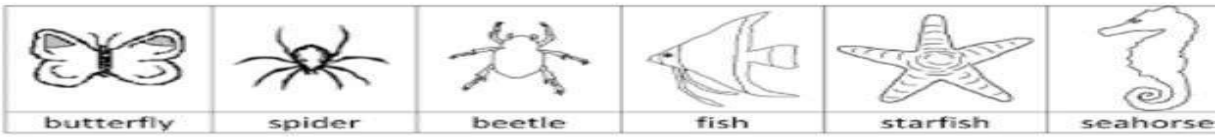

Ordinal Numbers. Write the answer and colour them:-

ORDINAL NUMBERS – FIND AND COLOR 5

If the butterfly is the first animal...

1) Which animal is fourth? _____
2) What place is the starfish in? _____
3) What place is the spider in? _____
4) Which animals is 3rd? _____
5) Which animal is last? _____
6) Color the second animal red.
7) Color the fourth animal orange.
8) Color the first animal yellow.
9) Color the 5th animal blue.
10) Color the third animal black.
11) Color the 6th animal green.

Q5.Write the place value of the underlined digit of the given numbers:-

154	50	447	7	843	800
345	_____	894	_____	334	_____
674	_____	253	_____	446	_____
451	_____	376	_____	625	_____
855	_____	542	_____	168	_____
369	_____	164	_____	738	_____
409	_____	389	_____	799	_____
707	_____	328	_____	848	_____

Q6. BRAIN TEASER

110	809	436	999	429	545	677	500
390	981	541	234	123	632	549	899

Find the numbers from the grid given above: -

(i) A number in which all the digits are same.

(ii) A number that has 6 in the hundred 's place.

(iii) A number in which the digit in hundreds place and ones place is same.

(iv) A number that comes between 109 and 111.

Q.7 Learn and write table 2 to 15 in your holidays homework notebook.

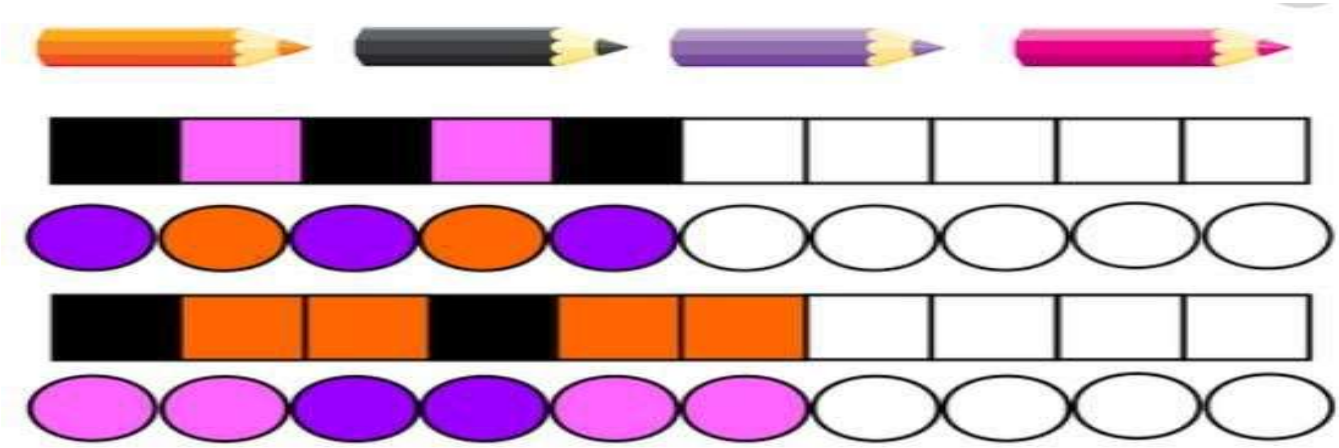

ACTIVITY (1)

MATHEMATICS MAGICAL FUN!!!!!

* Prepare a pattern on any one of the given below:- i

)A picture pattern ii) A number pattern iii) A poem

on numbers

EVS

My Body

Rearrange the letters to find the name of the body parts

A rea……

B ahnd……

C oens……

D infegsr……

E gel……..

F yees……..

G daeh……..

H cnek……..

Fill in the blanks

Smell, taste, see, hear, feel

1. I can…….. different shapes.
2. I can ……sweets.
3. I can…….... hot milk.
4. I can…….. sweet fragrance of flowers.
5. I can……. soft music.

Some parts in our body are in pairs. Write their names and draw their pictures.

……

……

……..

FAMILY

Q 1 Fill in the blanks

1. We should ……our elders.
2. A ……. family has one set of parents.
3. We should help each other by……the work.
4. A family has common …….
5. My sister is …….. of my parents.
6. My mother`s family is my …… family.
7. My father`s brother is my …….
8. In a …… family ever member shares the work.

Q 2. Paste the picture of your mother and write 5 lines about your mother

……

……

……

……

……

Q 1. What do you call these relatives:

1.Your mother's mother…….

2.Your mother's father……

3.Your father's mother……...

4. Your father's father……

5. Your mother's sister……...

6. Your father's sister……

Match

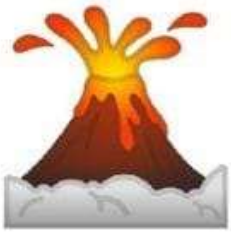

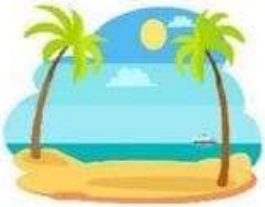

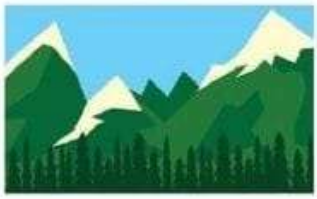

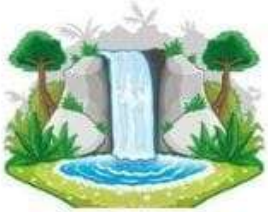

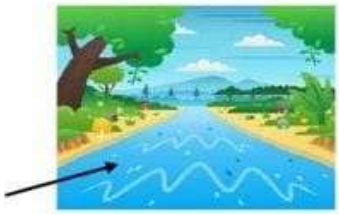

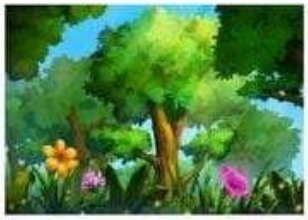

River

Mountains

Forest

Volcano

Waterfall

Beach

SURAJ EDUCATION

SOURCES OF WATER

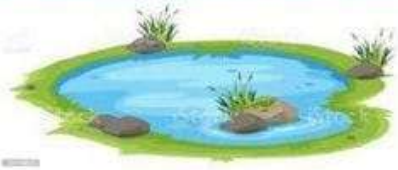

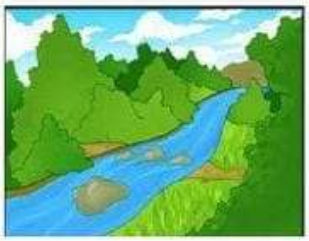

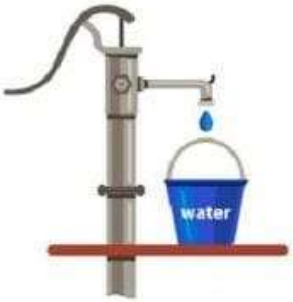

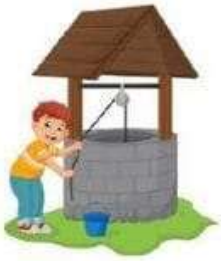

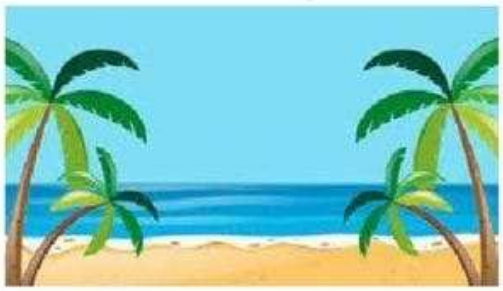

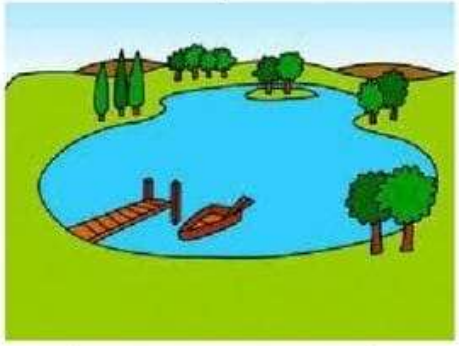

POND

BOREWELL

SEA

WELL

LAKE

RIVER

LIVEWORKSHEETS

SURAJ EDUCATION

Name: _____ Date: _____

Class: _____

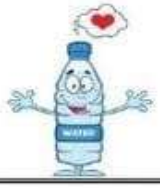

How we use water?

- Look at the pictures below and state how water is being used at home.

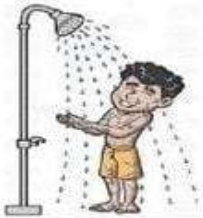

Showering

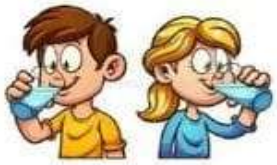

D_____

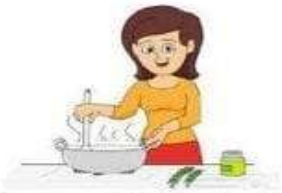

C_____

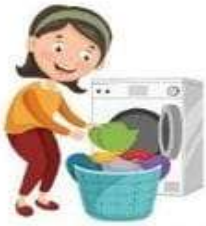

W_____ C_____

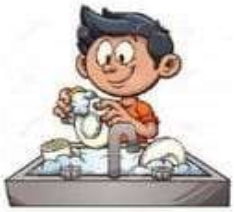

W_____ D_____

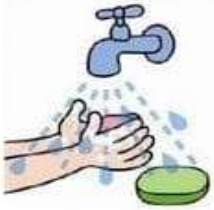

W_____ H_____

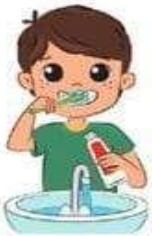

B_____ T_____

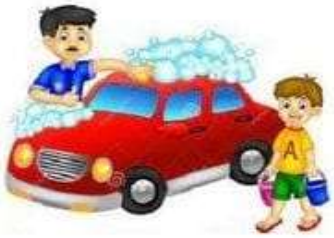

W_____ C_____

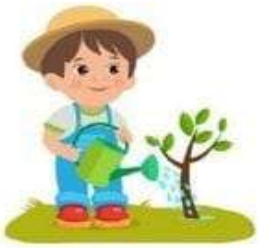

W_____ G_____

LIVEWORKSHEETS

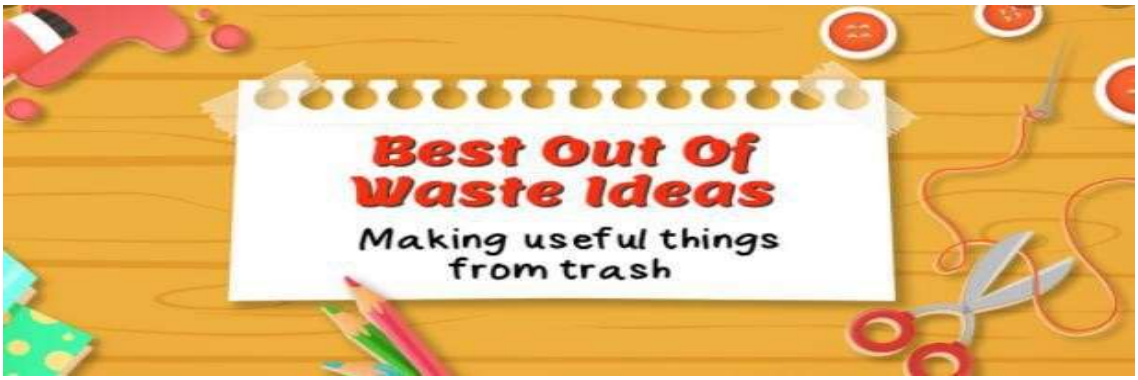

Activity 1

The Paper house

Competency- Creativity, Collaboration

Dear Kids

The shape, size and material used in the construction of house has changed over the years. Spend time with your grandparents and discuss with them about the difference in the type of house that you live in now and the type of house , they used to live in ,when they were of your age.

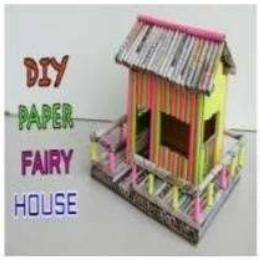

Make an attractive 3D Model of the alloted house by reusing and recycling materials like newspaper roll, old cardboard sheets, colours etc with the help of your parents.

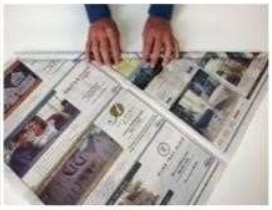

Type of House:-

1) Hut

2)House Boat

3)Sky scrapers or Multi story building

4) Tree house

ACTIVITY - 2

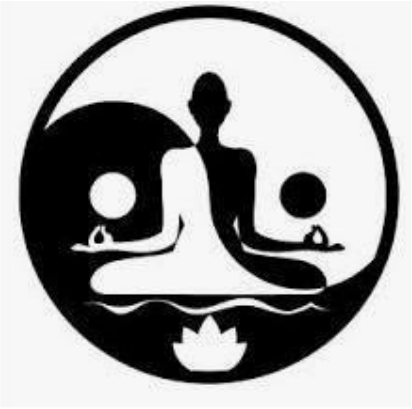

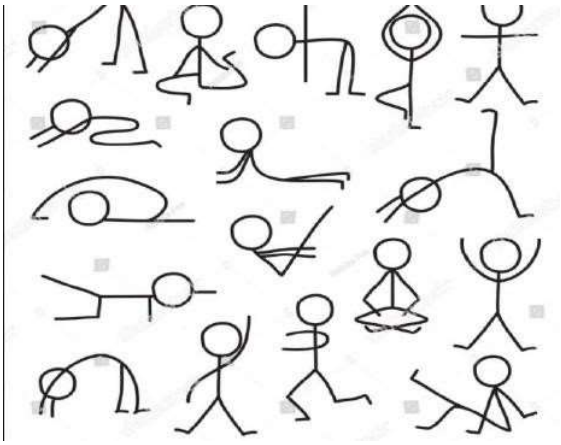

YIN AND YANG (YOGA)

Yin and Yang are the Taoist concepts which describe the two relative qualities in present in everything. Yin is more internal ,cooling, passive and downward. Yang is more external, dynamic, warming and upward. When these terms are applied in yoga, Yin Yoga is a slower practice where poses are passively held for longer.

Creative Coloring

Draw and colour your favourite yoga postures in stick drawing style in your scrap file and YIN and YANG symbol on A-3 sheet.

SUBJECT : COMPUTERS

Children, we learn about uses of computer. Here are some questions based on the various uses of computer. Answer the following questions.

Q1. Choose the correct answer: -

1. Which of the following is true about computer?

(i) Computer can run

(ii) Computer can sing

(iii) Computer can eat

(iv) We can type on a computer

2. The full form of PC is

(i) Process Computer (ii) Private Computer

(iii)Personal Computer (iv) Perfect Computer

Q2. Write True and False: -

1. A desktop computer needs a battery ( )

2. A computer can be used to design clothes ( )

3. A computer can take its own decision ( )

4. Computers are used in banks to keep records

of the customers and their accounts ( )

Q3. Answer in one word or a sentence:-

A. Computer can store a large amount of ……

B. A computer can be used to book …….

C. We can use a computer to draw ……..

D. ……. are smaller than desktop computers but larger than tablets.

Q4. Look at the pictures and write what are they doing on a computer ?

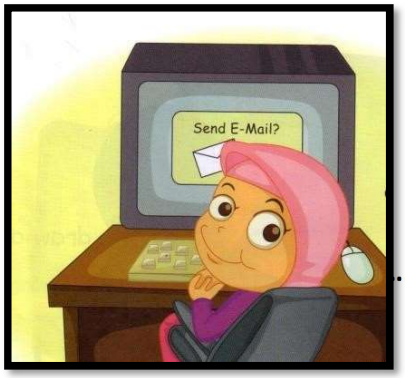

……

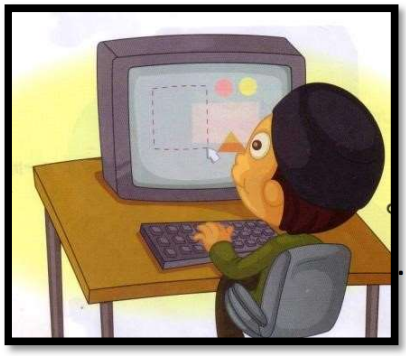

……

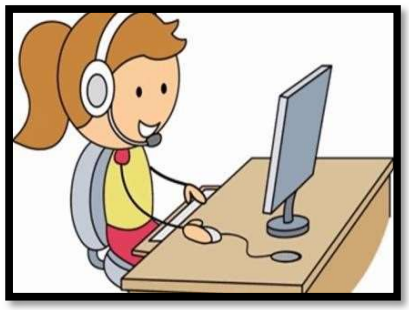

……

Q5. Write two uses of computer at school.

……
…… ……..
……
…… ……..

Q6. Write two places where you have seen a computer.

……
……
……
…….

HANDS ON ACTIVITIES FOR COMPUTERS

Activity 1: Collect the pictures of computer peripherals and paste them on a A4 size coloured sheet with a Title “Computer peripherals” at the top and a beautiful border round the edges.

Acitvity 2

5.

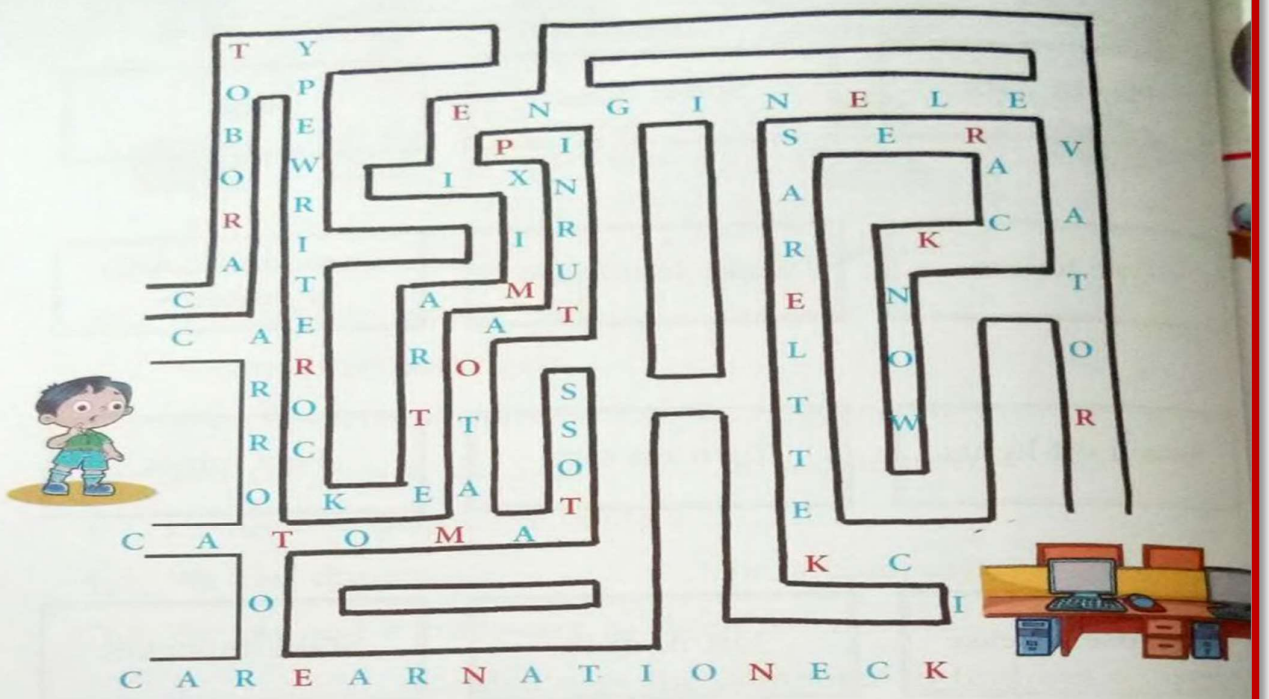

The names of machines arranged in correct word-ladder will help Raman find his way to reach the computer lab.